matemática

1° básico

nombre

curso fecha

PAUTA ACTIVIDADES: LECTURA Y REPRESENTACIÓN DE NÚMEROS MENORES A 20

1. Cuente cuántos elementos hay y escriba el número varias veces.

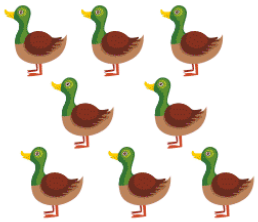

8 8 8 8 8 8 8 8 8

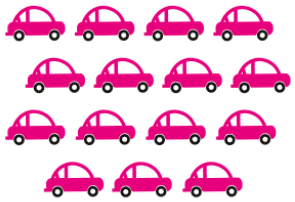

15 15 15 15 15 15 15 15

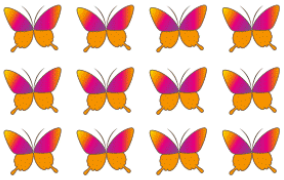

12 12 12 12 12 12 12 12

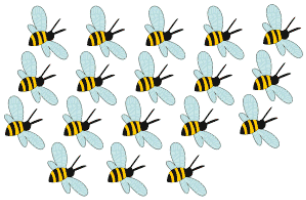

18 18 18 18 18 18 18 18

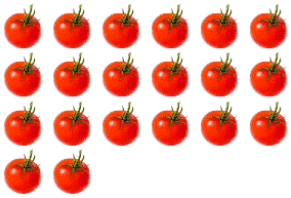

20 20 20 20 20 20

2.

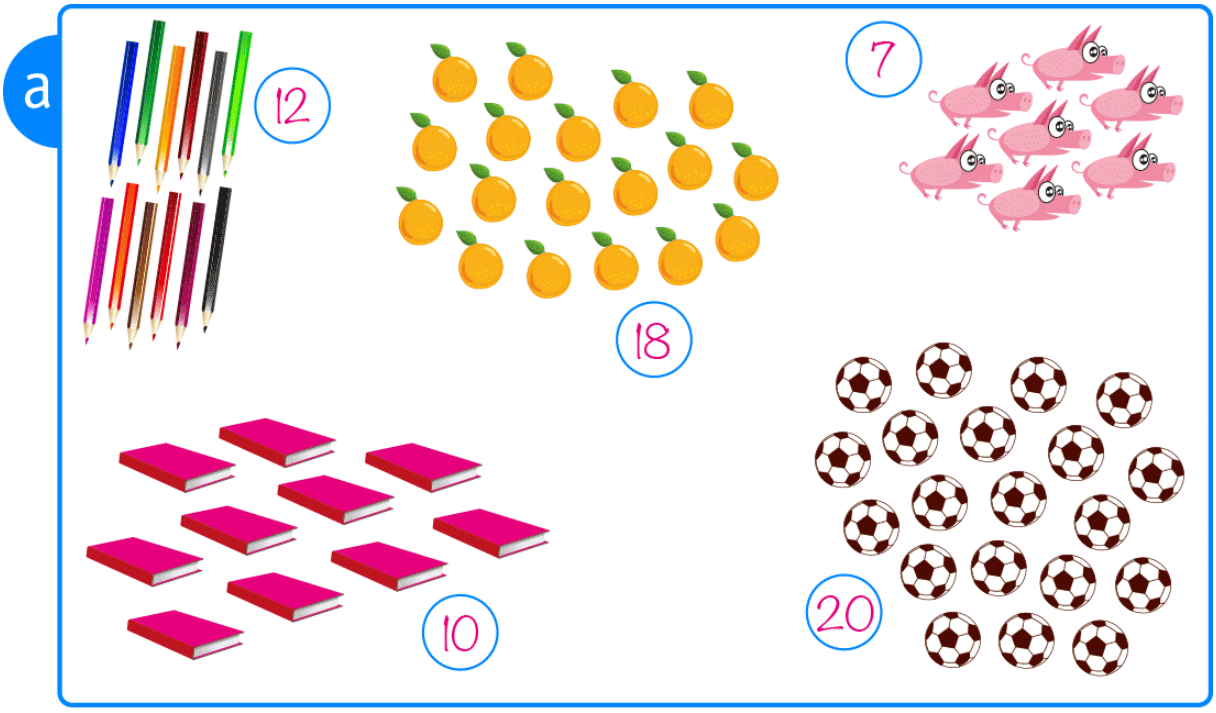

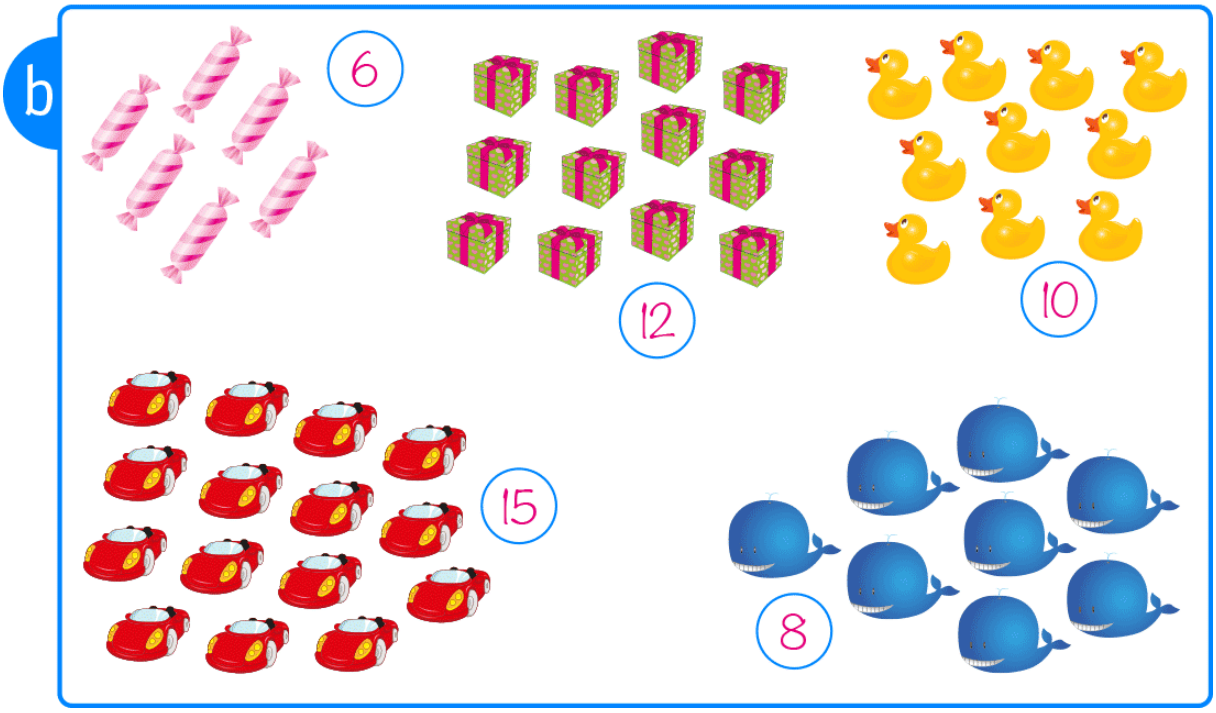

Cuente y escriba en el círculo la cantidad de elementos que hay en cada caso:

3.

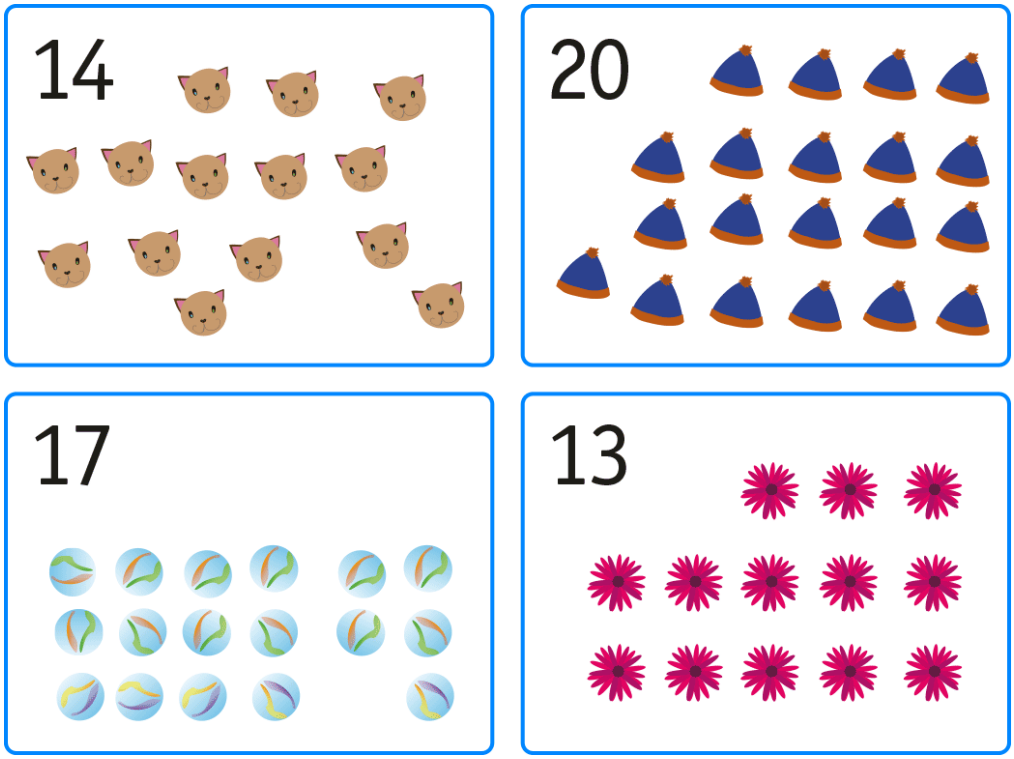

Dibuje elementos de acuerdo al número que se indica en cada recuadro:

4.

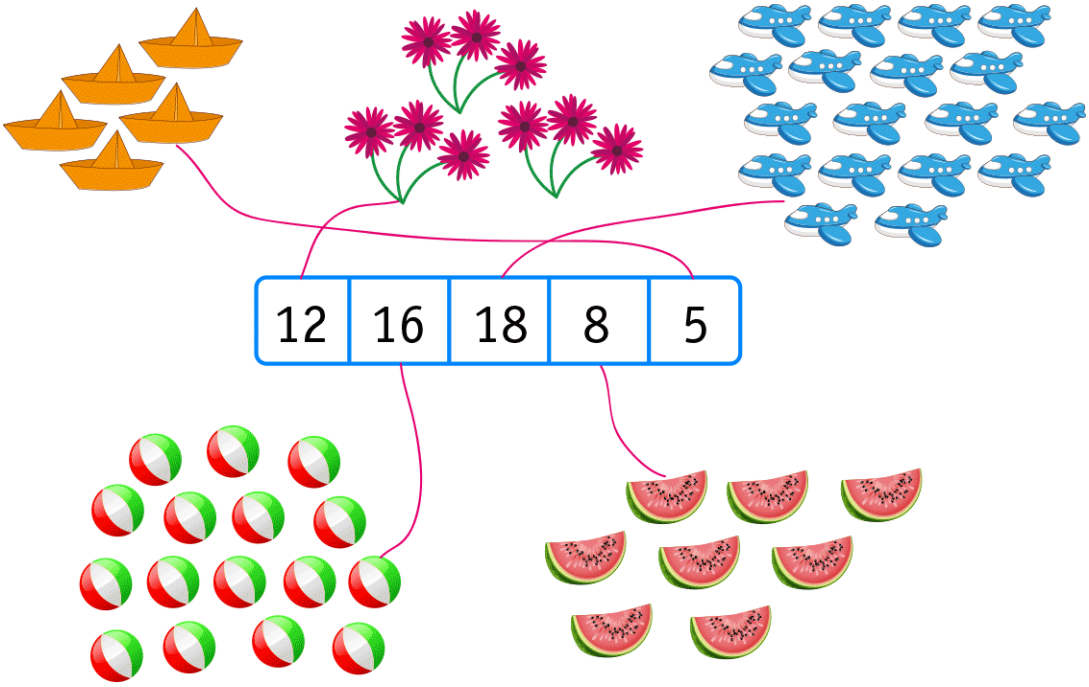

Cuente cada grupo de figuras y una con su respectivo número:

5.

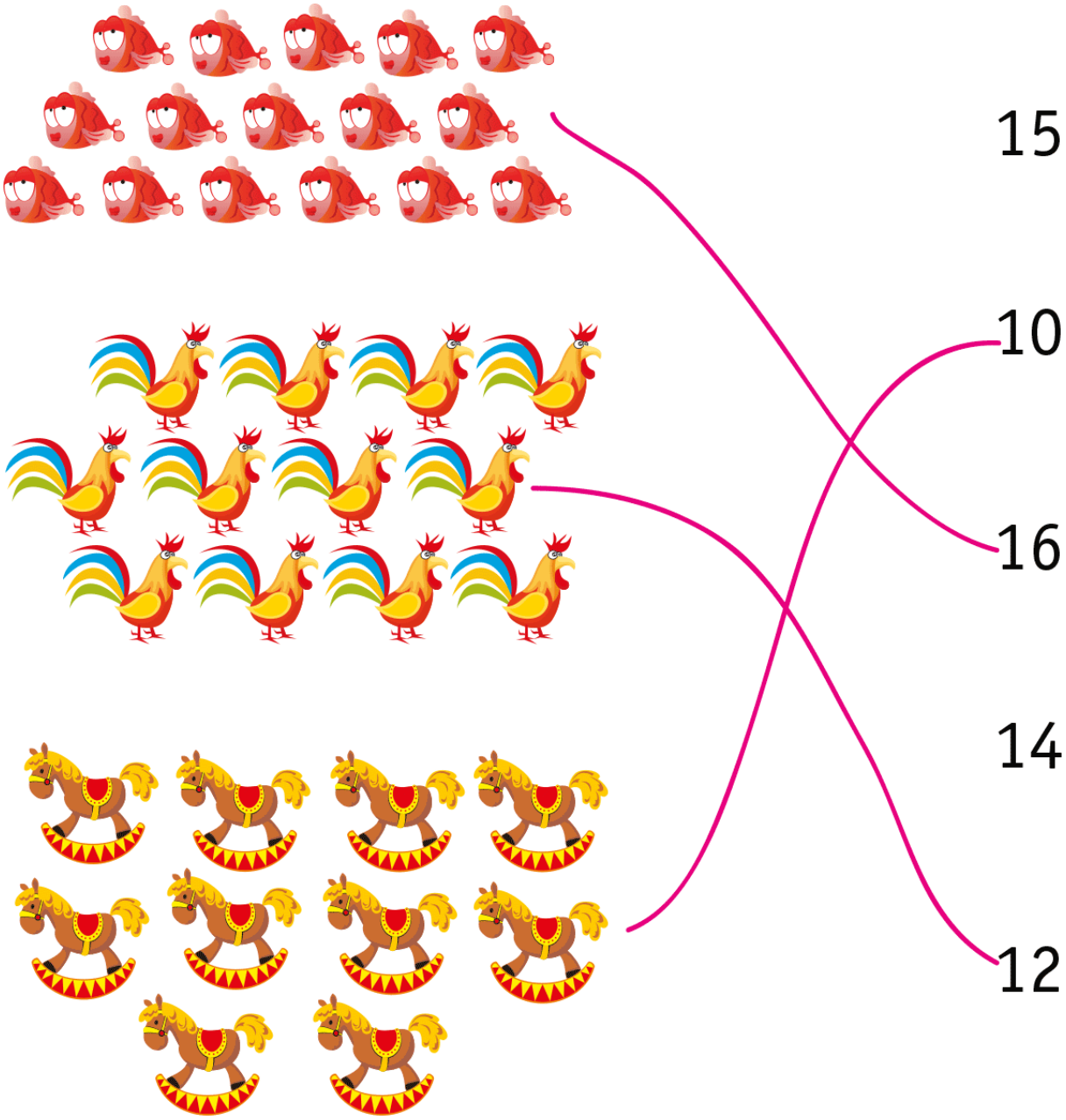

Cuente los elementos y una con el número que corresponde:

Elaborado por: Fundación AraucaníAprende

Texto e imágenes modificadas por: Ministerio de Educación de Chile